Name: _____ Date: ____ / ____ / _____

Subtract the given coins and write the answer

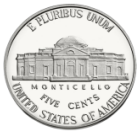	-	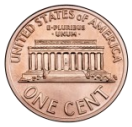	=	¢4
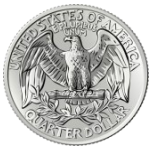	-	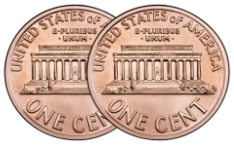	=	
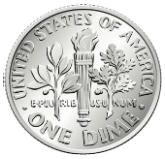	-	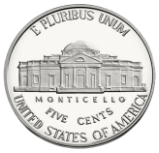	=	
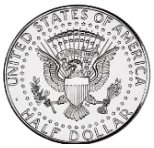	-	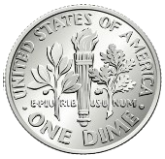	=	
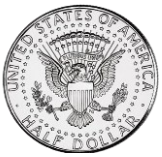	-	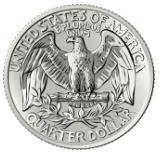	=	
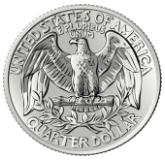	-	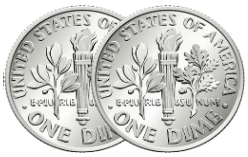	=	
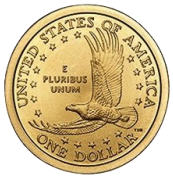	-	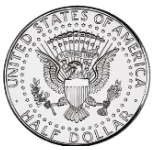	=	
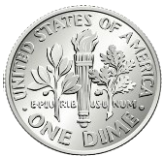	-	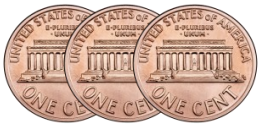	=	

Name: _____ Date: ____ / ____ / _____

Subtract the given notes and write the answer

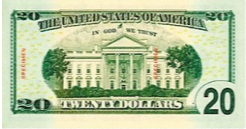	-	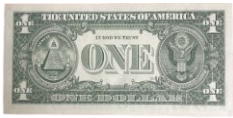	=	$19
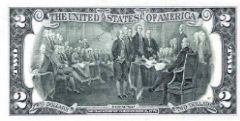	-	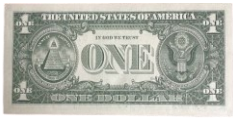	=	
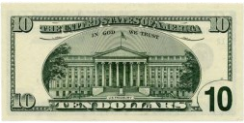	-	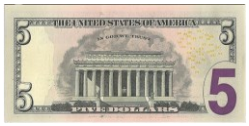	=	
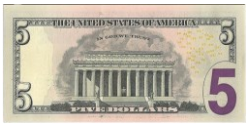	-	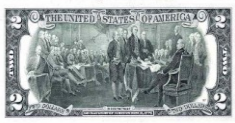	=	
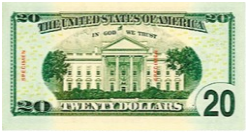	-	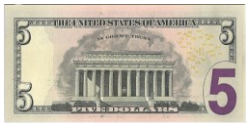	=	
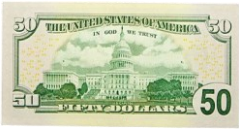	-	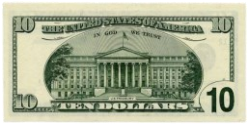	=	
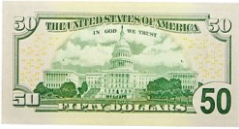	-	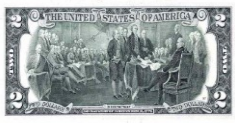	=	
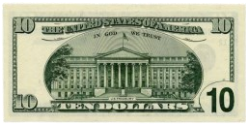	-	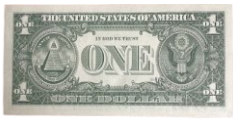	=	