Name: _____ Date: ____ / ____ / _____

Read the statement, see the images and tick the correct answer

1)

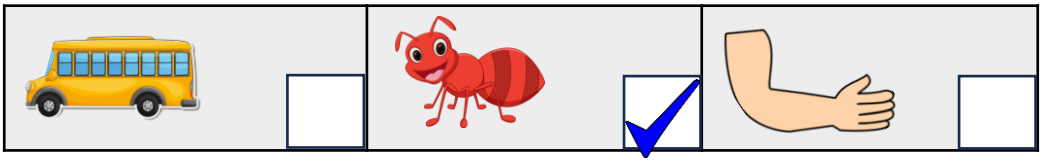

Which one has 5 mm length?

2)

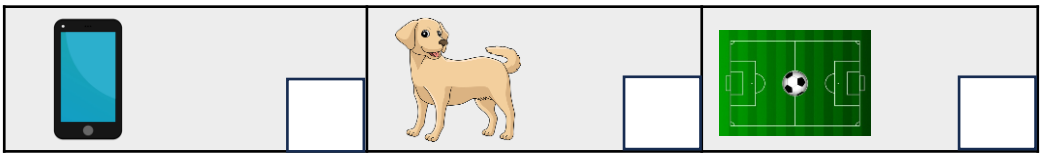

Which one has 15 cm length?

3)

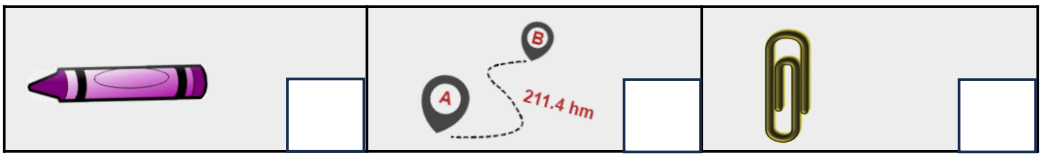

Which one has 1 mm thickness?

4)

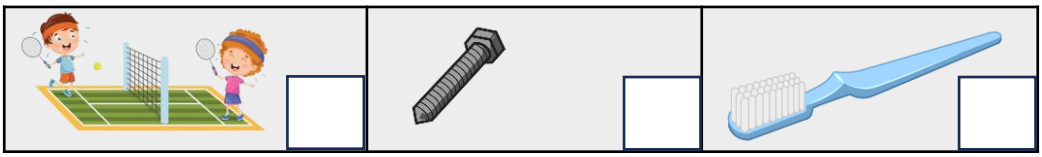

Which one has 20 m length?

5)

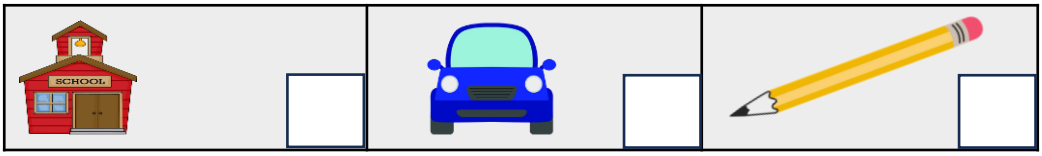

Which one has 10 cm length?

6)

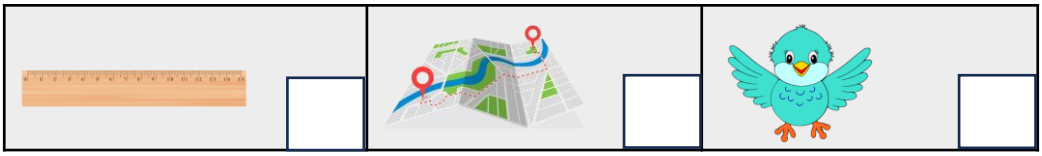

Which one has 20 km length?