Name: _____ Date: ____ / ____ / _____

Subtract 0 from a given number and write the answer

10 - 0 = 10

55 - 0 =

39 - 0 =

76 - 0 =

43 - 0 =

64 - 0 =

25 - 0 =

99 - 0 =

87 - 0 =

Name: _____ Date: ____ / ____ / _____

Subtract 0 from a given number and write the answer

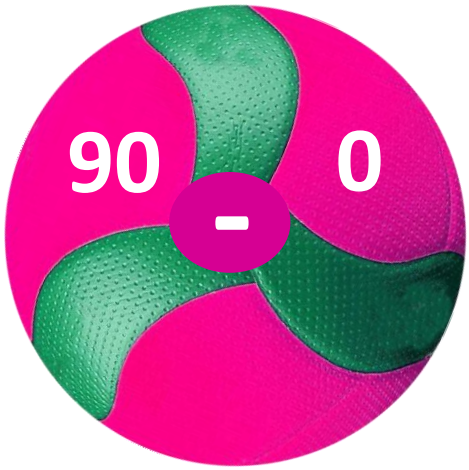

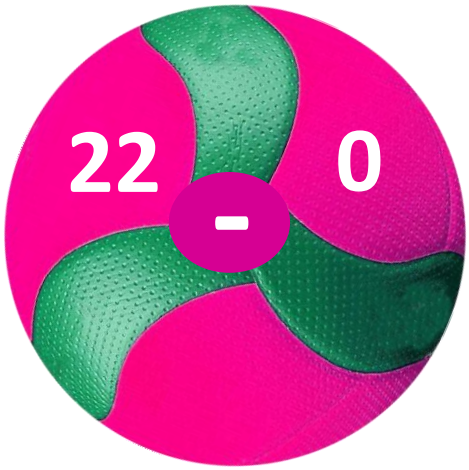

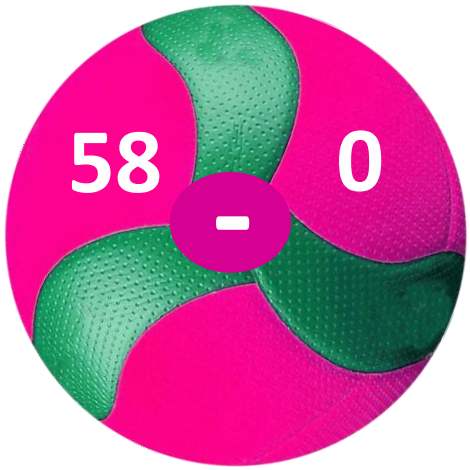

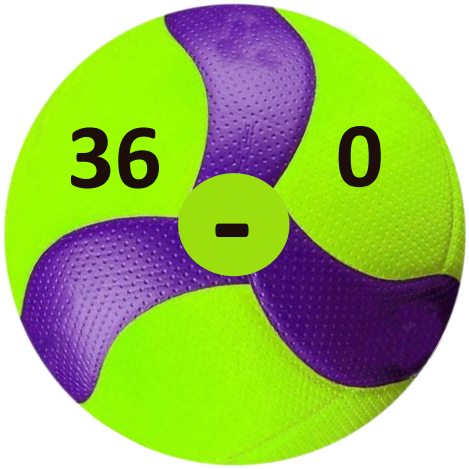

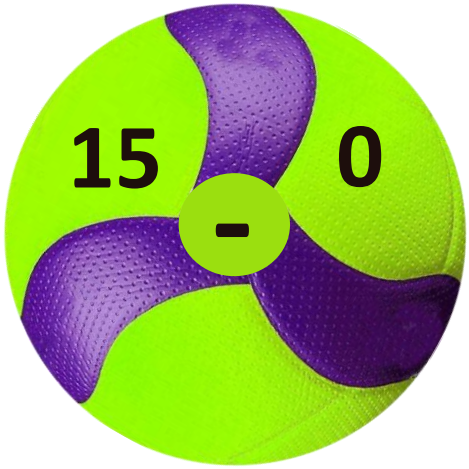

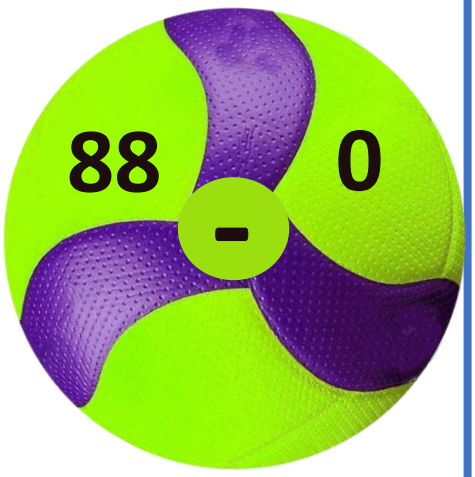

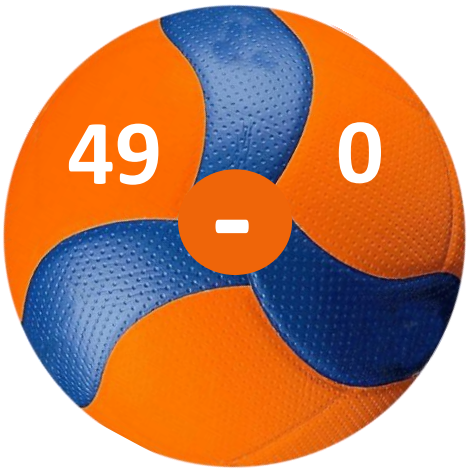

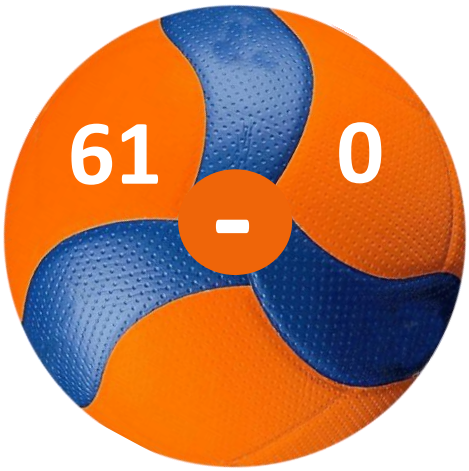

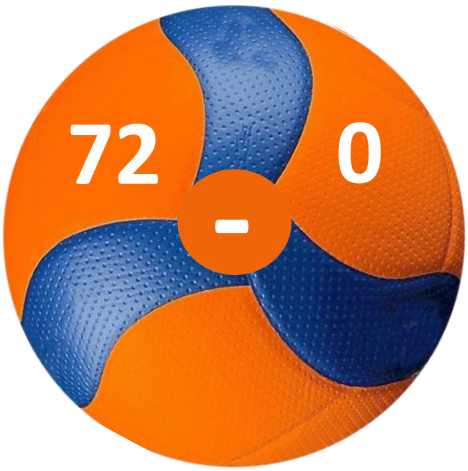