3d
Shapes

Write the names of the following shapes shown in the pictures

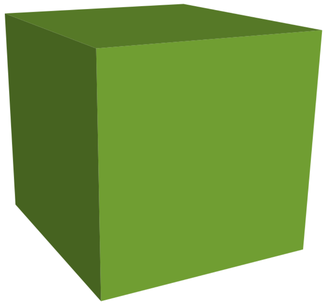

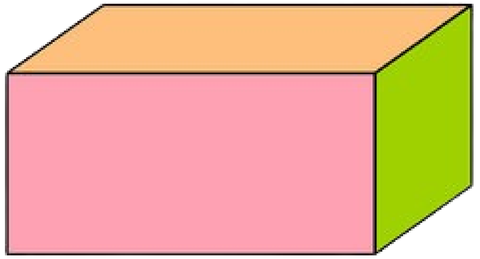

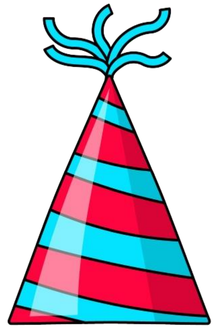

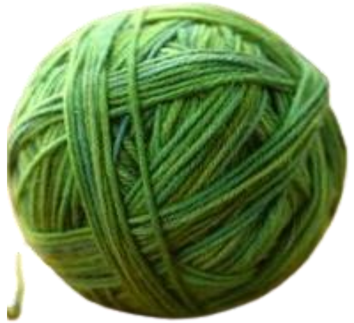

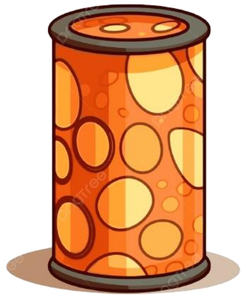

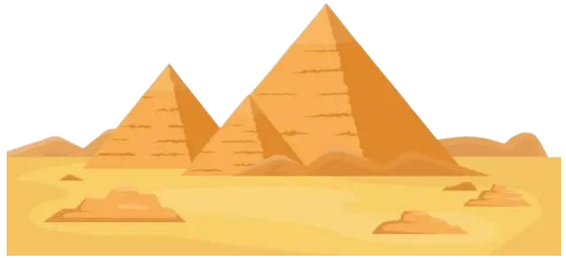

Look at the pictures below and identify the 3D shapes.

- The shape of the ball is a _____.

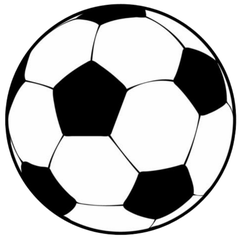

- The shape of the box is a _____.

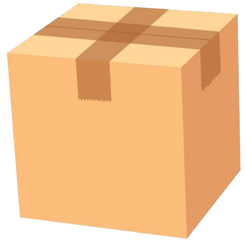

- The shape of the can is a _____.

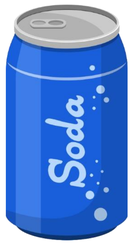

- The shape of the ice cream cone is a _____.

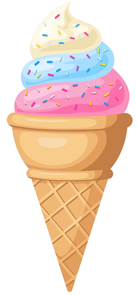

Match the Name of the 3D Shape with its properties:

cube	-	Has two circular bases and a curved side
sphere	-	Has one circular base, a slanted side, and one vertex at the top
cylinder	-	Has 6 square faces
cuboid	-	Has no edges or vertices and is perfectly round
cone	-	Has 6 rectangle faces

Choose the three-dimensional shape (3D).

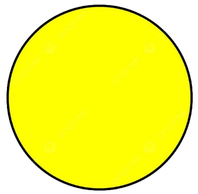

circle

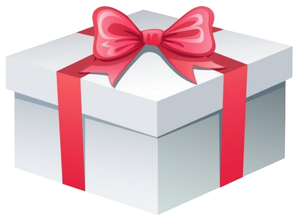

cuboid

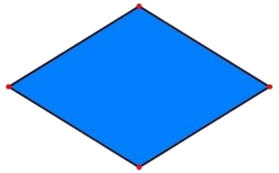

Quadrilaterals

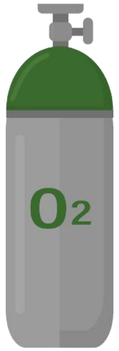

cylinder

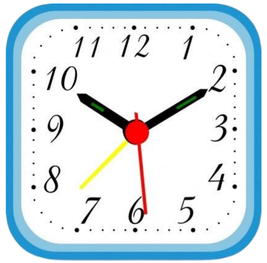

square

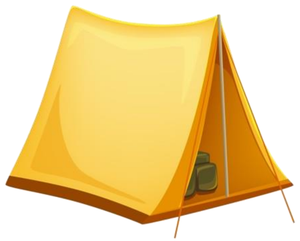

prism