

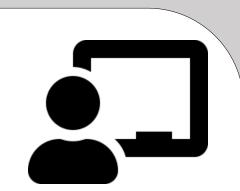
Difference between

ordinal and cardinal





Find and write the ordinal numbers.



Twenty - forth

24th

Forty - seventh

Fifty - first

Seventy - eighth

Thirty - fifth

Ninety - second

Third

Eighty -sixth

Sixty - nineth


Fortieth

Twenty - fifth

Thirty - forth


Second

Ninety - third






Find and write the ordinal numbers.




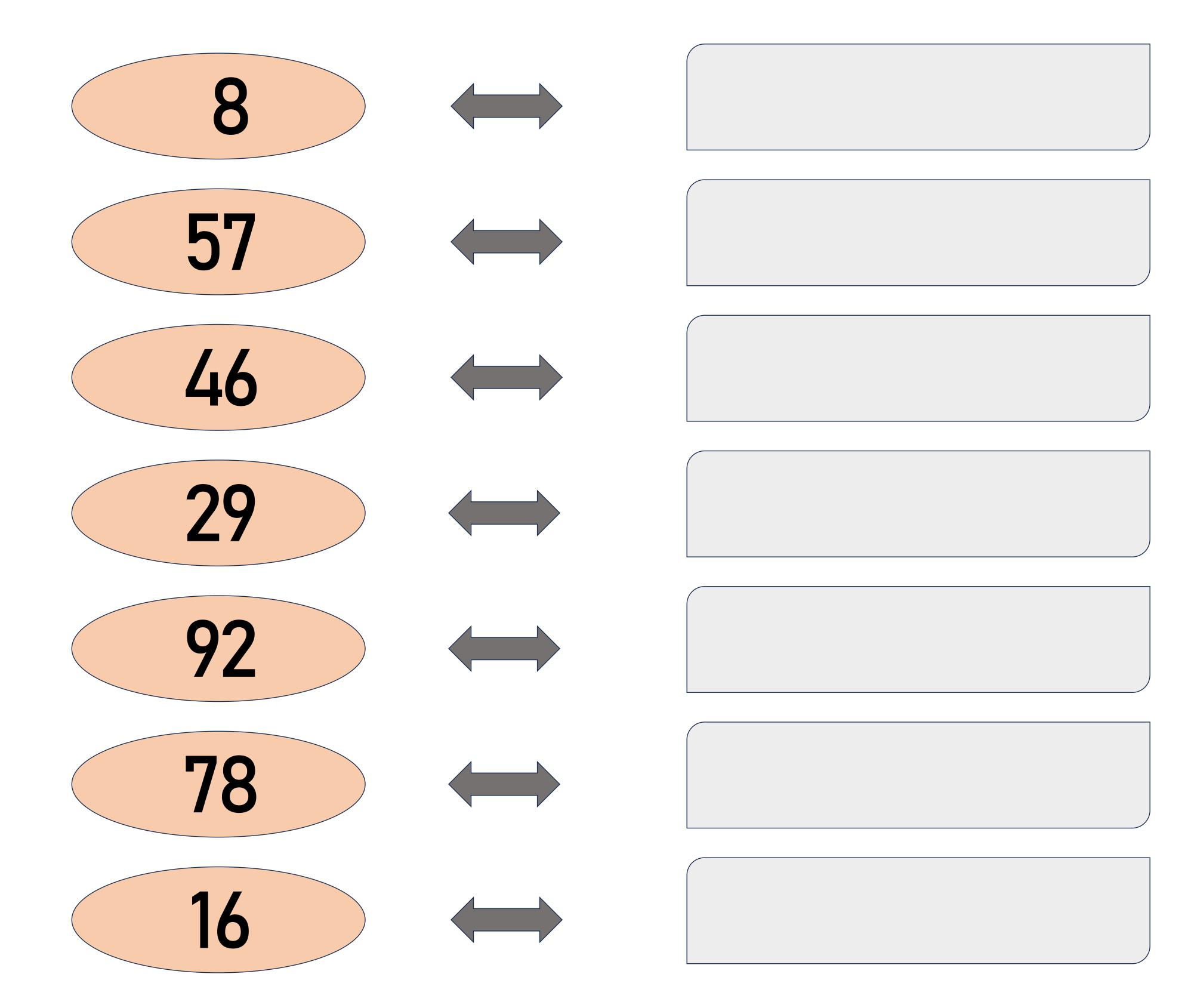






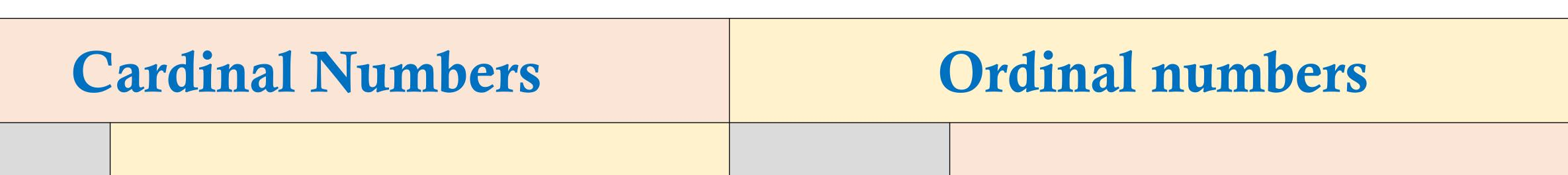
Find and write the cardinal numbers.

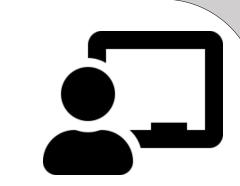










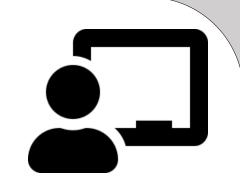



11			Eleventh
		83 rd	
38	Thirty eight		
		56 th	
24			Twenty forth








Answer the following questions.














- There are ____ fishes in the 4th tank.
- There are 3 fishes in the ____ tank.
- There are 5 fishes in the ____ tank.
- There are ____ fishes in the 1st tank.
- There are 6 fishes in the ____ tank.

