Addition with Europe Money

Add the coins

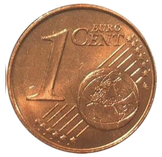

+

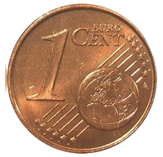

=

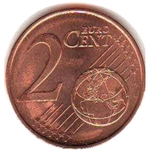

+

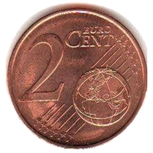

=

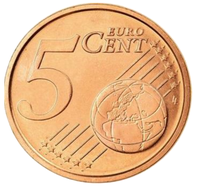

+

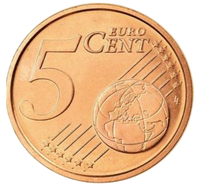

=

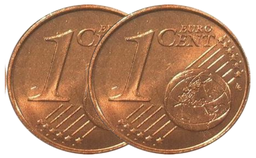

+

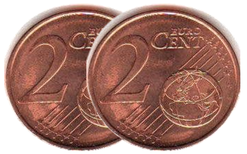

+

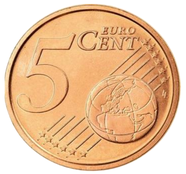

=

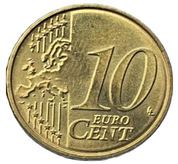
10
EURO CENT

+

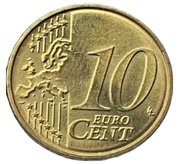
10
EURO CENT

=

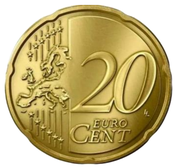
20
EURO CENT

+

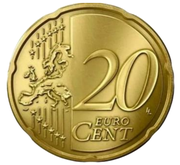
20
EURO CENT

=

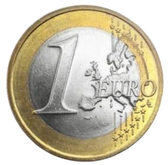

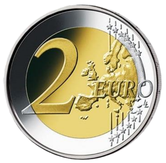

1
EURO

+

2
EURO

=

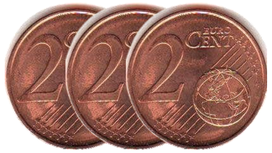

+

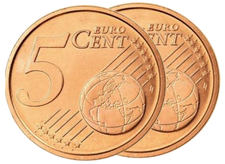

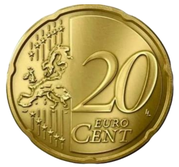

5
EURO CENT

+

20
EURO CENT

=

Add the notes

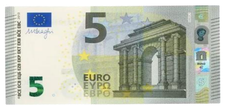
+
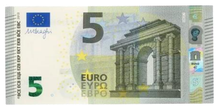
=

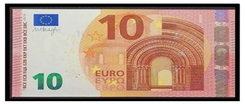
+
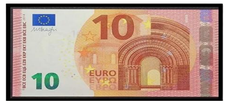
=

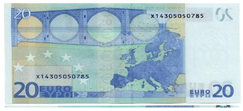
+
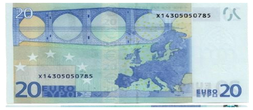
=

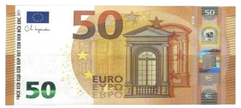
+
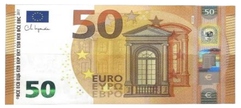
=

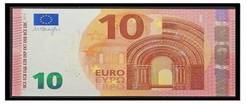
+
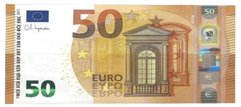
=

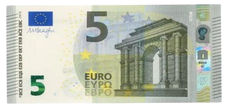
+
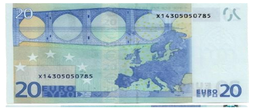
=

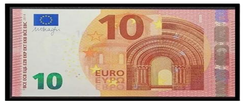
+
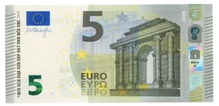
+
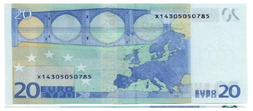
=

1. Find the total cost of the given items. **(Eurocents).**

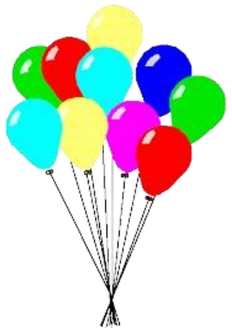

20

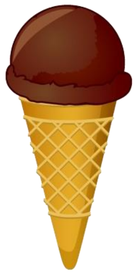

50

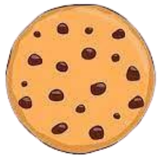

15

2. Find the total cost of the given items.

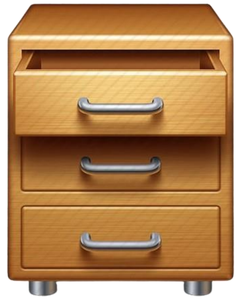

€40

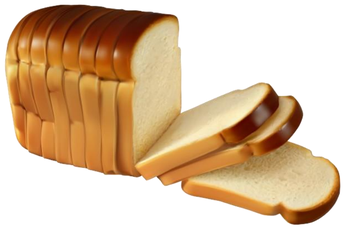

€10

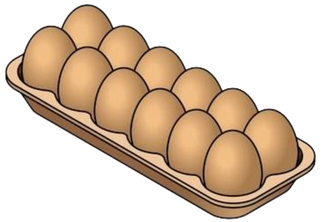

€5