Time with Sun and Moon

Whole day is divided into two format. What are they?

What are the parts of whole day?

Write the name for the given pictures

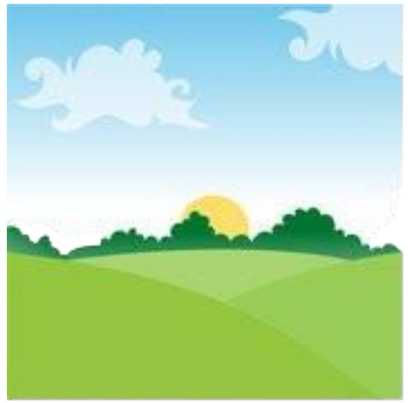

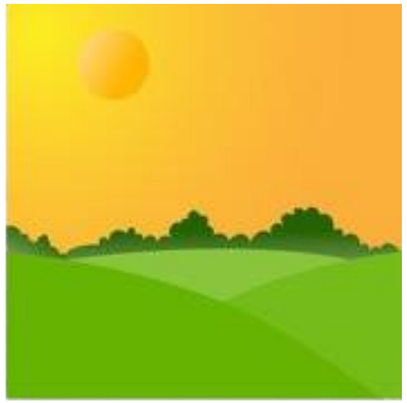

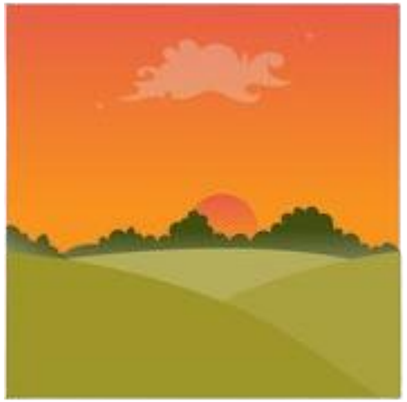

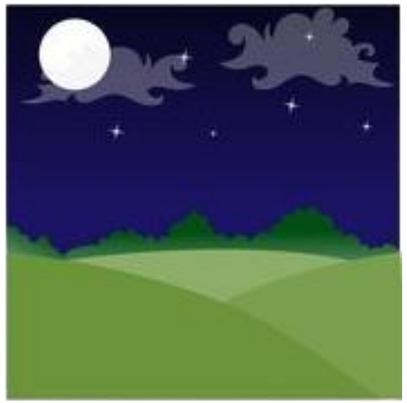

Find the part of the whole day

The sun is rising in the sky.

The sun is setting.

The moon and stars are in the sky.

The sun is in the middle of the sky.

The sun is starting to go down in the sky.

The sky is getting dark.

When will we do these activities

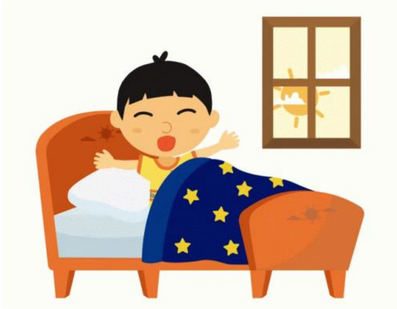

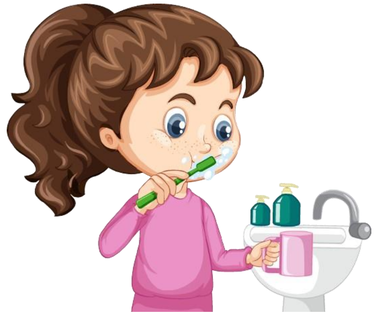

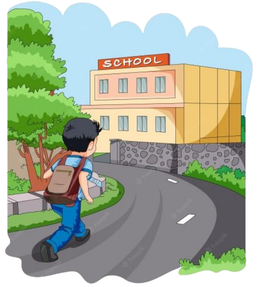

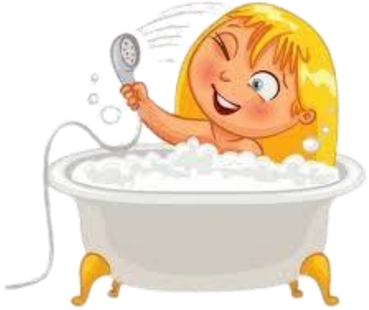

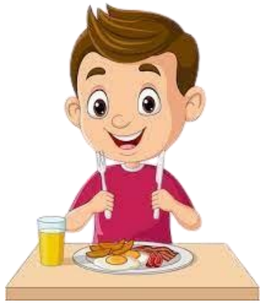

When will we do these activities

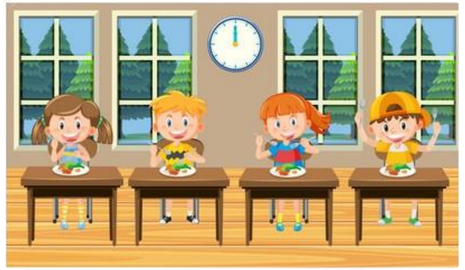

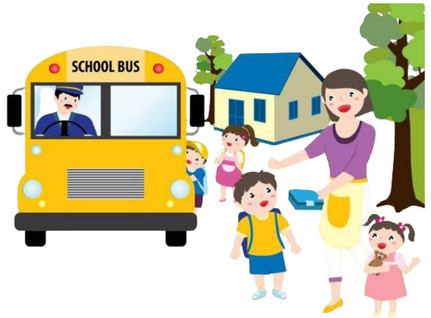

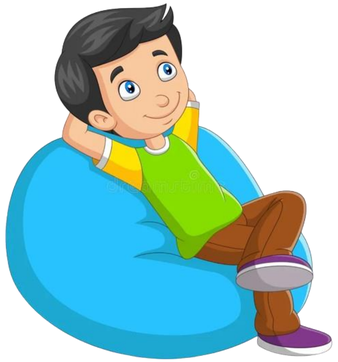

When will we do these activities

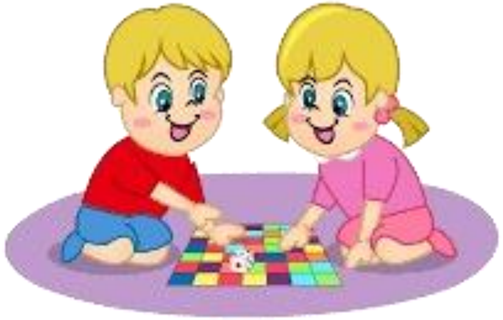

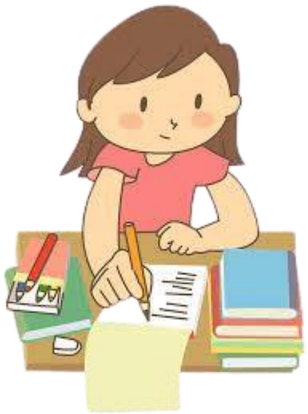

When will we do these activities

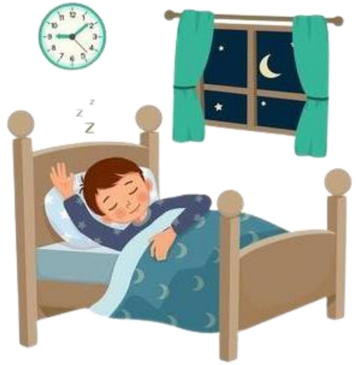

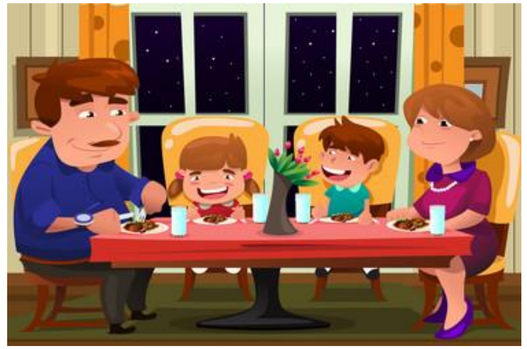