Metric units of measuring length

(subtraction and conversion without regrouping)

1) Subtract 22 millimeters from 43 millimeters.

Solution:

	millimeters
	4 3
-	2 2

So, answer is _____.

Convert the answer into centimeters

Solution:

2) Subtract 16 meters from 18 meters.

Convert the answer into millimeters

Solution:

	meters
	1 8
-	1 6

So, answer is _____.

Solution:

3) Subtract 24 kilometers from 47 kilometers.

Solution:

	kilometers
	4 7
-	2 4

So, answer is _____.

Convert the answer into meters

Solution:

4) Subtract 15 centimeters from 58 centimeters.

Solution:

	centimeters
	5 8
-	1 5

So, answer is _____.

Convert the answer into millimeters

Solution:

5) Subtract 34 millimeters from 65 millimeters.

Solution:

	millimeters
	6 5
-	3 4

So, answer is _____.

Convert the answer into meters

Solution:

6) Subtract 47 meters from 79 meters.

Convert the answer into kliometers

Solution:

	meters
	7 9
-	4 7

So, answer is _____.

Solution: