Addition with objects

Example 1

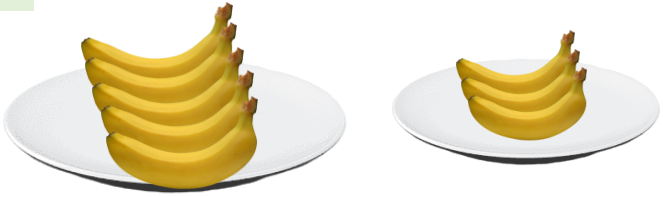

: How many bananas are there in both plates?

Solution :

In 1st plate, we have 5 bananas.

In 2nd plate, we have 3 bananas.

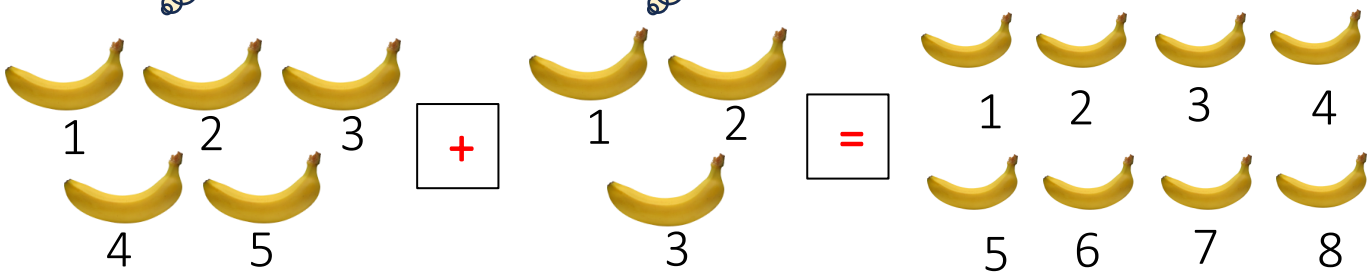

The number of bananas in both plates = **8**

Example 2

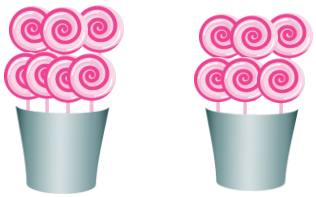

: How many candies are there in both cups?

Solution :

In 1st cup, we have 7 candies.

In 2nd cup, we have 6 candies.

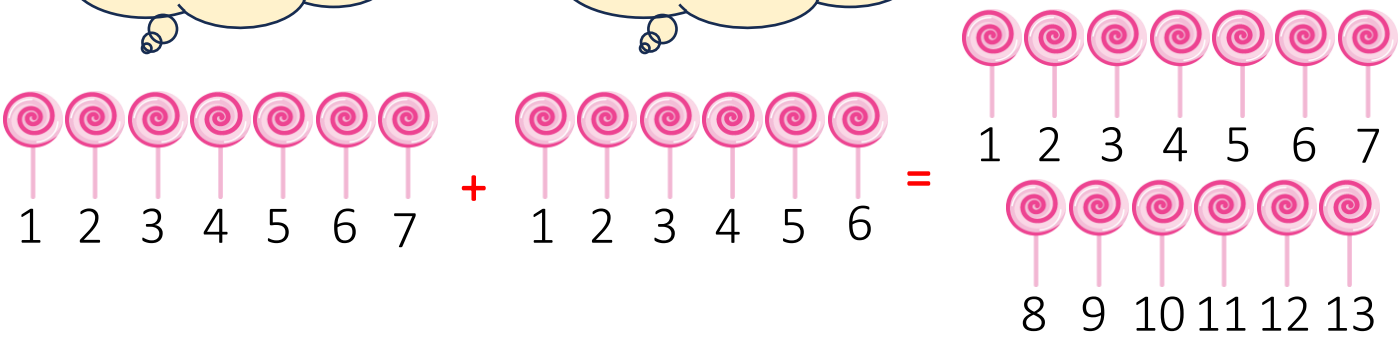

The number of candies in both cups = 13

Example 3:

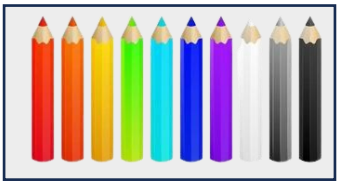

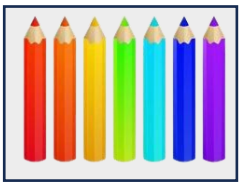

How many pencils are there in both boxes?

Solution :

In 1st box, we have 10 pencils.

In 2nd box, we have 7 pencils.

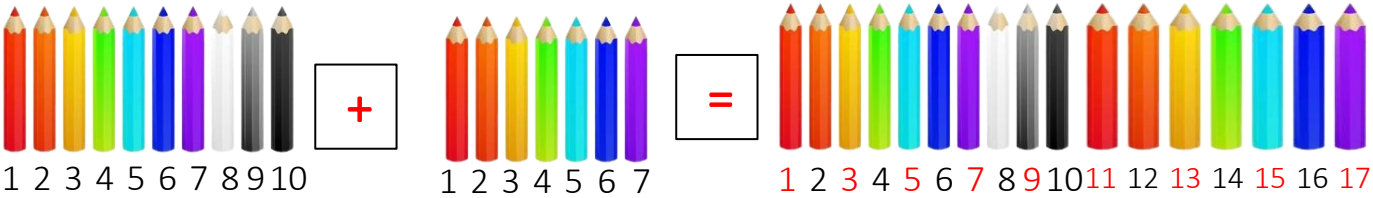

The number of pencils in both boxes = 17

Example 4:

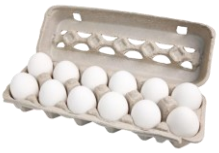

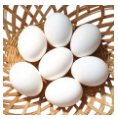

How many eggs are there in both trays?

Solution :

In 1st tray, we have 12 eggs.

In 2nd tray, we have 7 eggs.

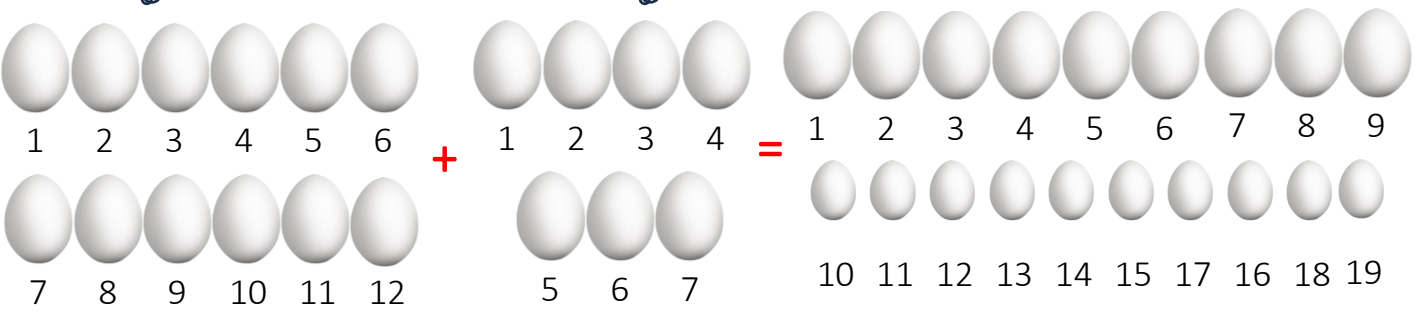

The number of eggs in both trays = 19

Example 5:

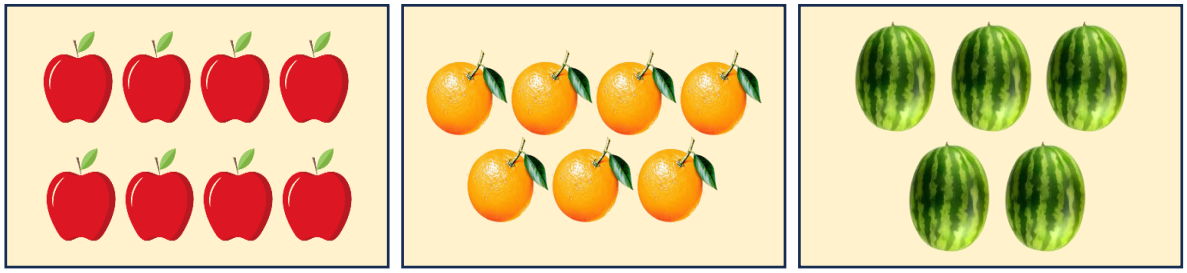

1. Find the number of apples and oranges?
2. Find the number of apples and melons?
3. Find the number of oranges and melons?

Solution :

1.

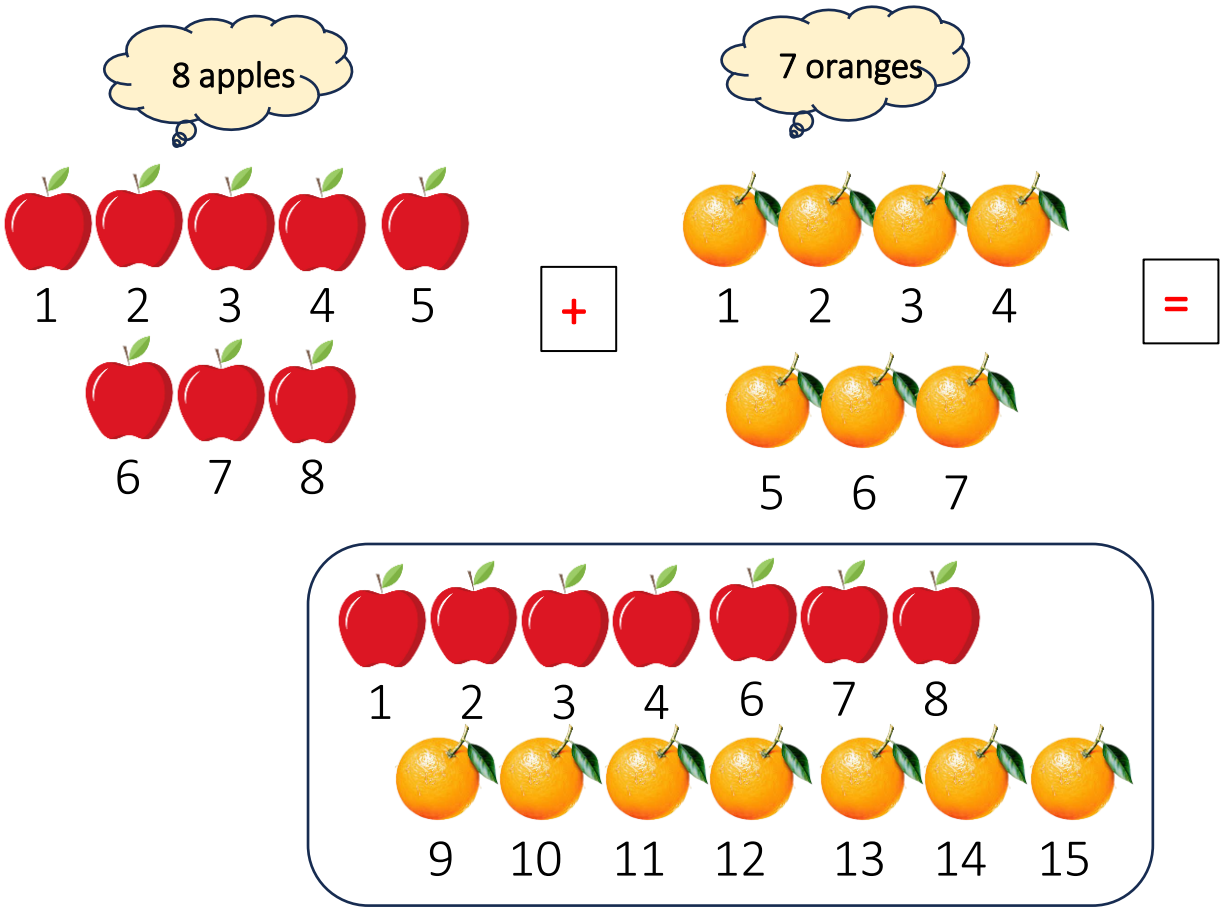

The number of apples and oranges :

The number of apples and oranges = 15

2.

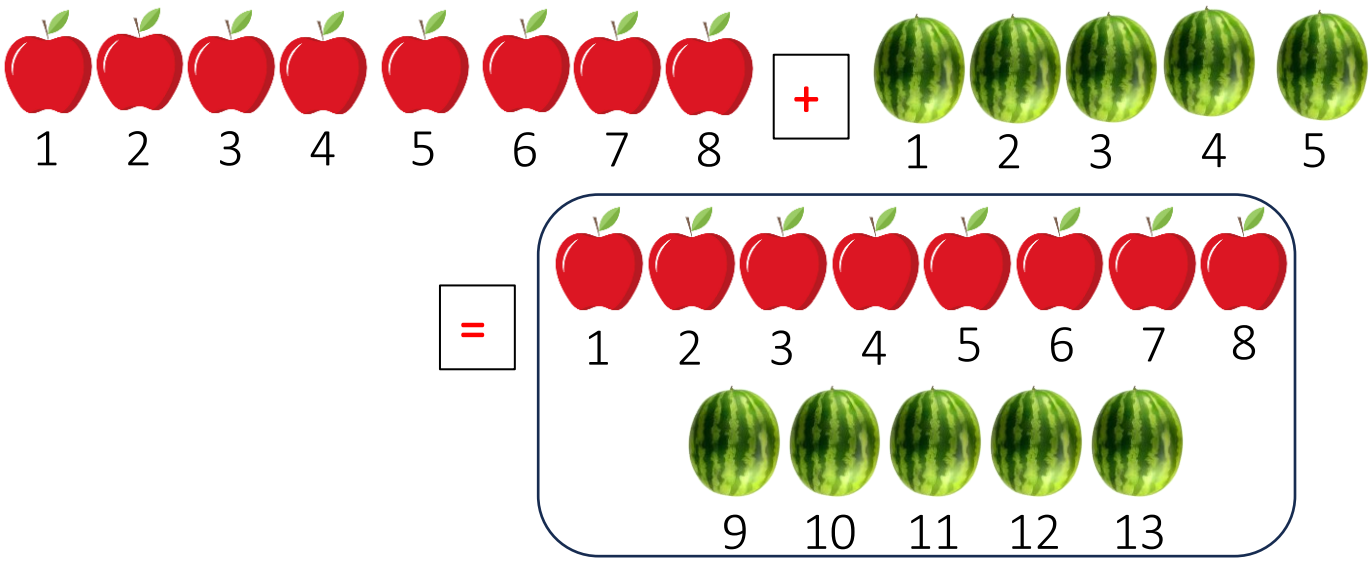

The number of apples and melons :

8 apples

5 melons

The number of apples and melons = 13

3.

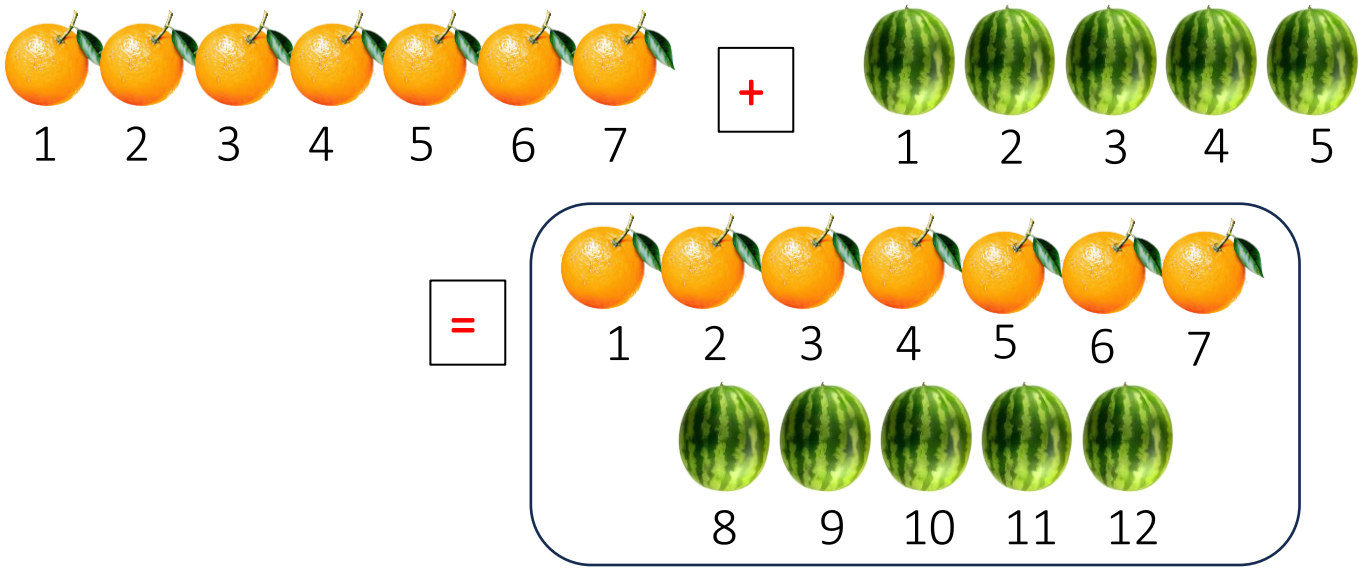

The number of oranges and melons :

7 oranges

5 melons

The number of oranges and melons = 12